Enigme n°3 : cycle 1

Jeu de formes (niveau 1)

Un carré, un rond et un triangle doivent se trouver dans chaque ligne et dans chaque colonne

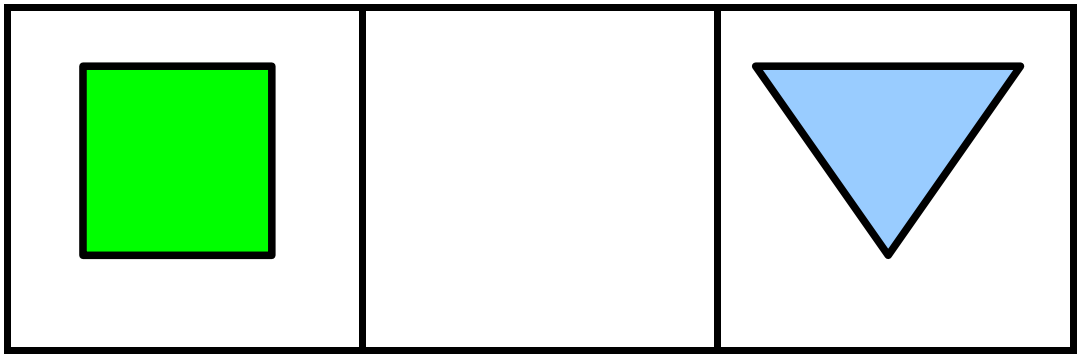

Dans cette ligne, il manque un …….

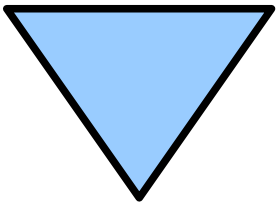

le triangle

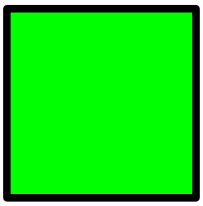

le carré

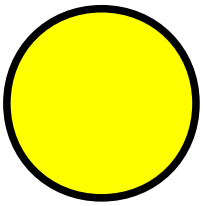

le rond

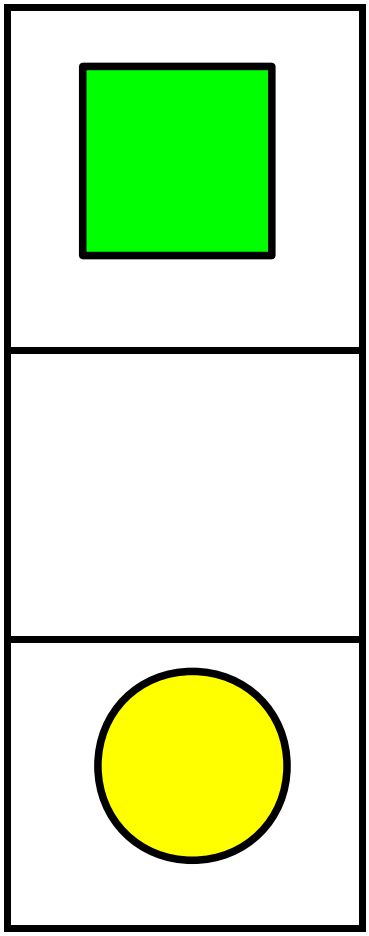

Dans cette colonne, il manque un …….

Enigme n°3 : cycle 1

Jeu de formes (niveau 2)

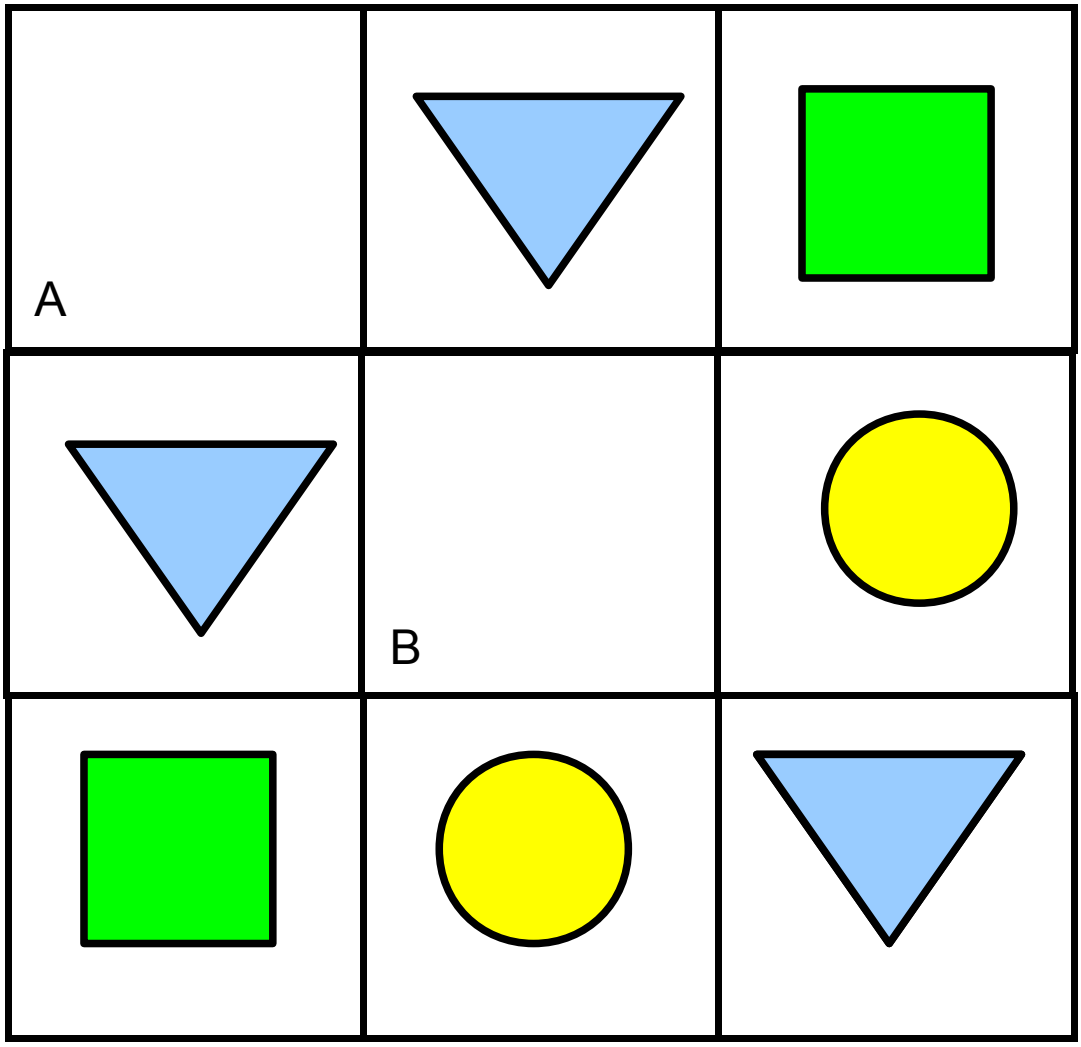

Un carré, un rond et un triangle doivent se trouver dans chaque ligne et dans chaque colonne

Quelles formes manque-t-il dans ce tableau?

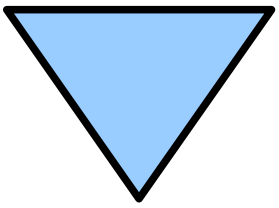

le triangle

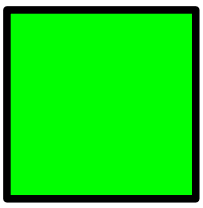

le carré

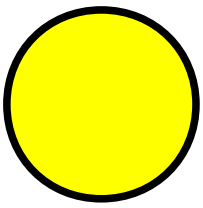

le rond

Réponse :
Le carré vert est en ….....

Enigme n°3 : cycle 1

Jeu de formes (niveau 3)

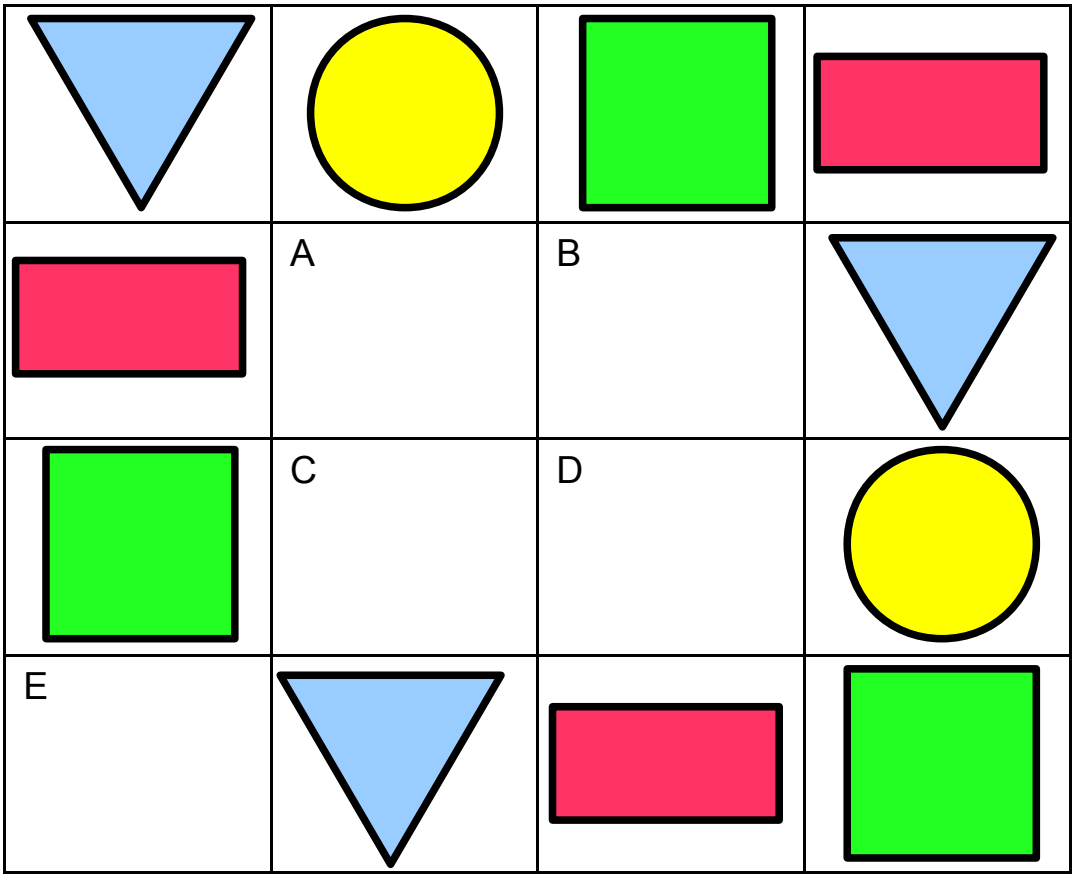

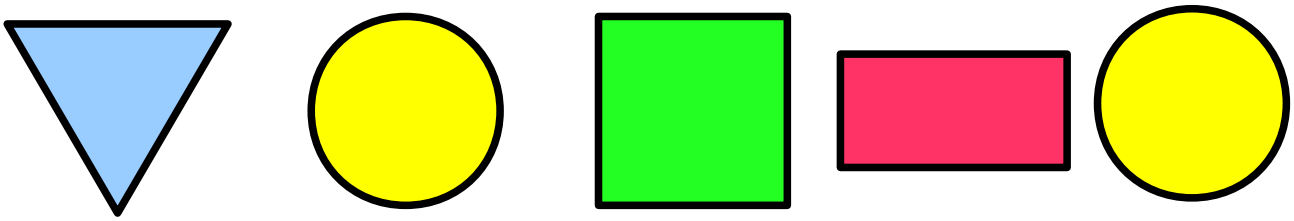

Place ces formes de manière à avoir 4 formes différentes dans chaque ligne et dans chaque colonne.

Réponse : Le rectangle rouge est en .....

Matériel à utiliser éventuellement

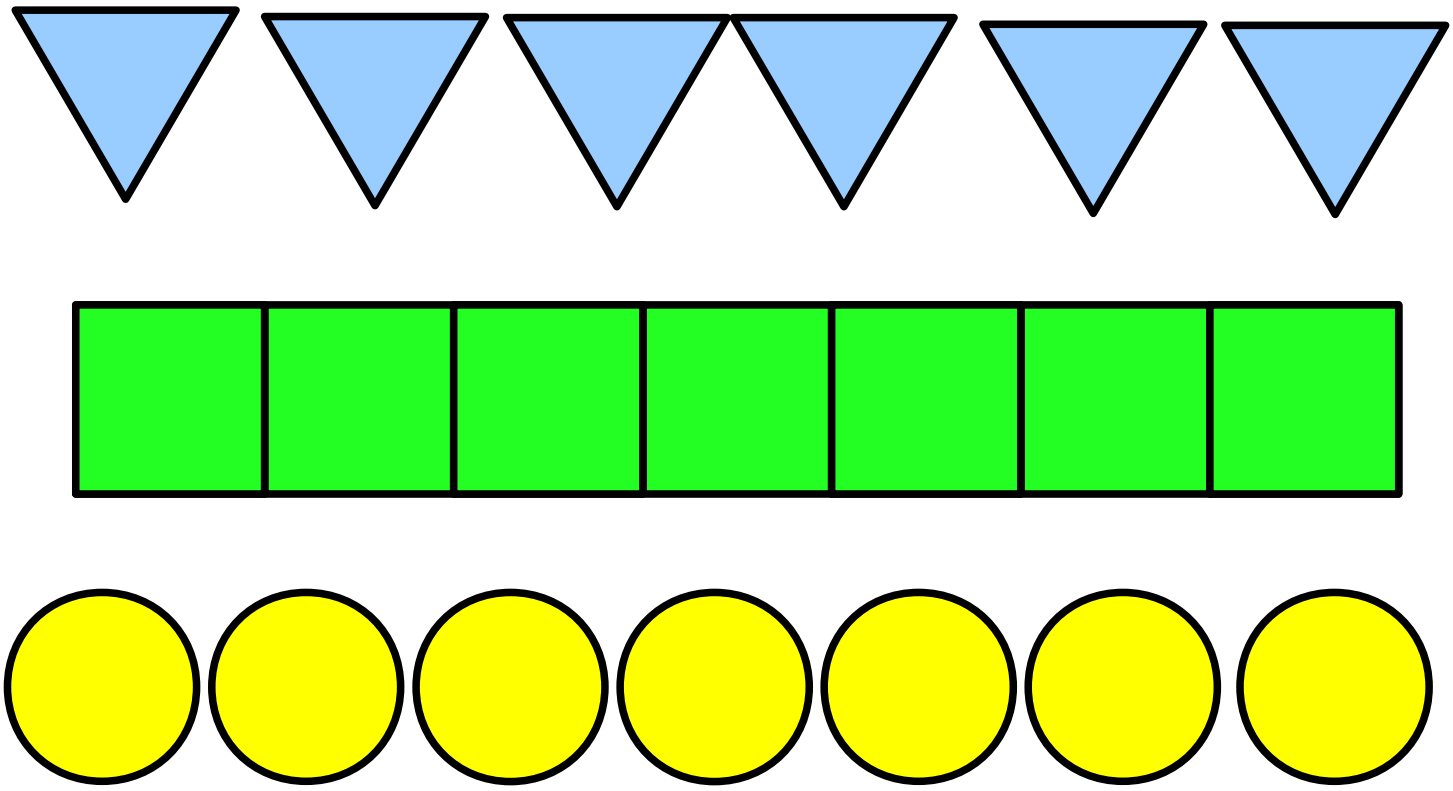

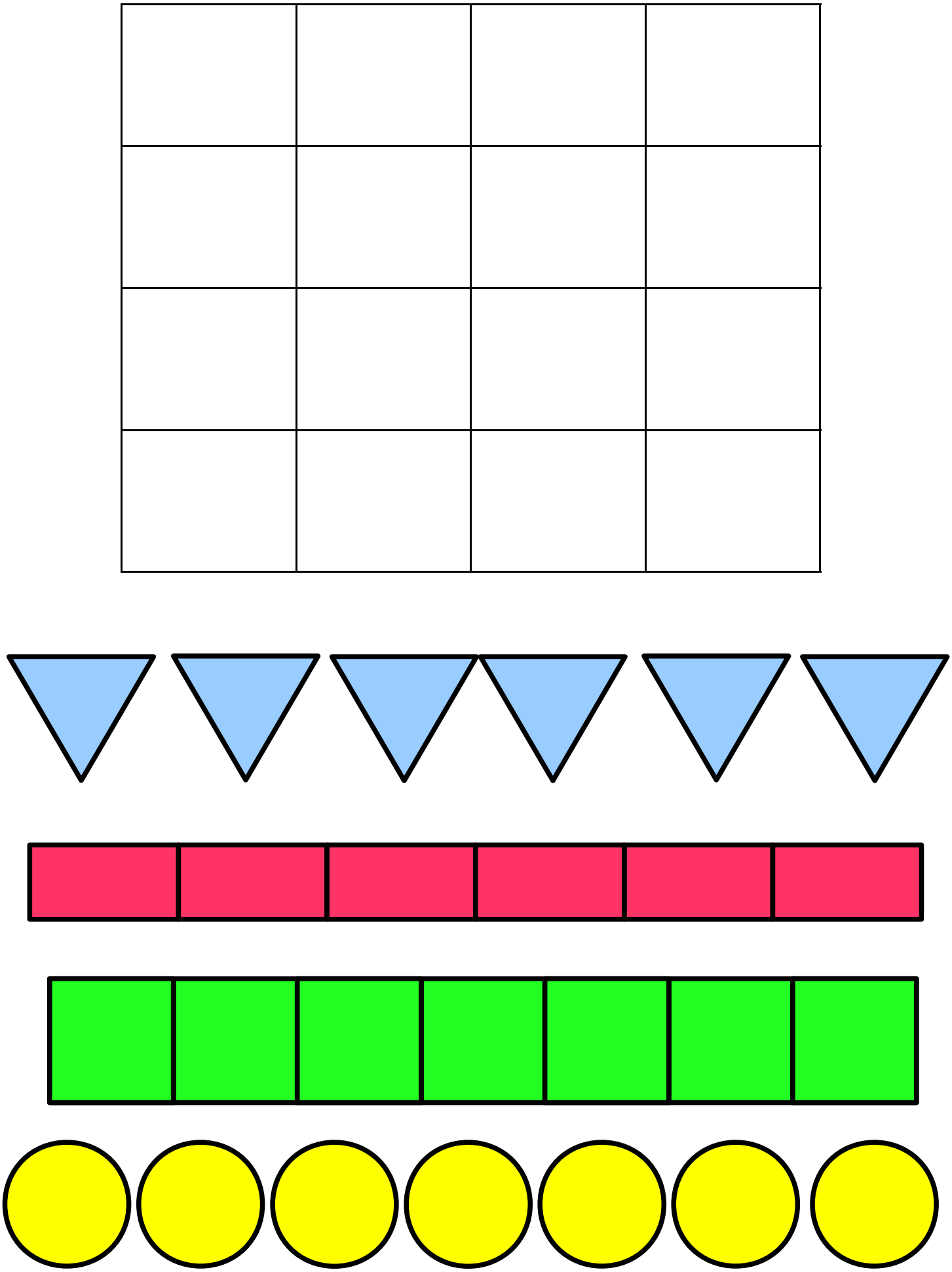